

Addition using pictures

Name: _____

Date: _____

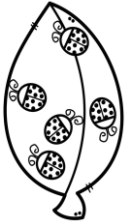
Count the ladybugs to solve the problem.



$$7 + 1 = \boxed{8}$$



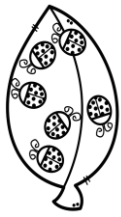
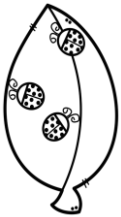
$$+ = \boxed{}$$



$$+ = \boxed{}$$



$$+ = \boxed{}$$



$$+ = \boxed{}$$



$$+ = \boxed{}$$



$$+ = \boxed{}$$



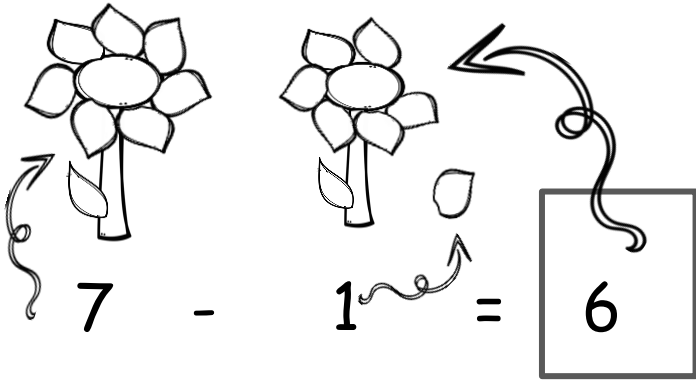
$$+ = \boxed{}$$


Subtraction using pictures


Name: _____

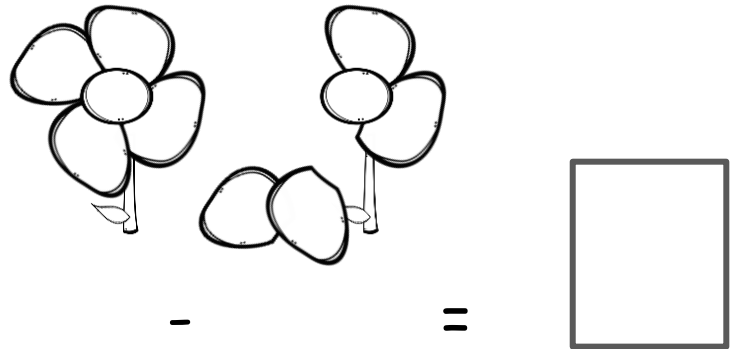
Date: _____


Count the petals to solve the problem.

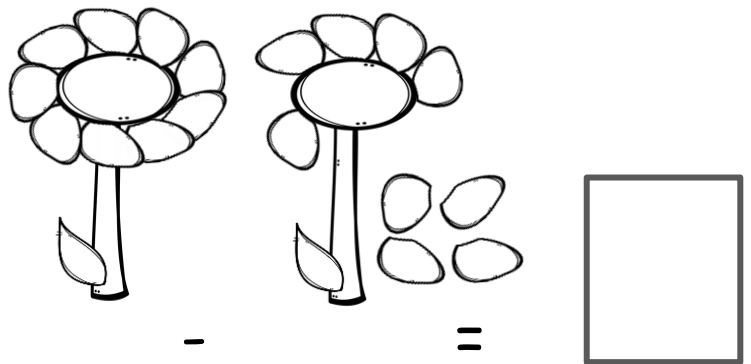

$$7 - 1 = \boxed{6}$$



$$5 - 3 = \boxed{}$$

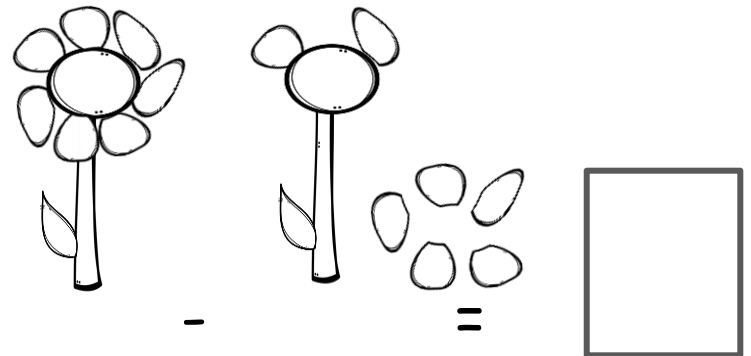

$$6 - 2 = \boxed{}$$


$$4 - 2 = \boxed{}$$


$$8 - 3 = \boxed{}$$


$$9 - 4 = \boxed{}$$


$$5 - 2 = \boxed{}$$


$$6 - 3 = \boxed{}$$